Name the 3D Shape

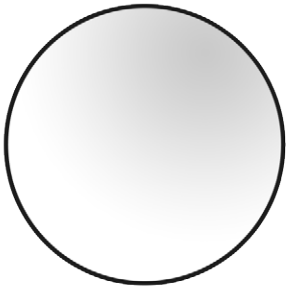

Number of faces _____
Number of vertices _____
Name _____

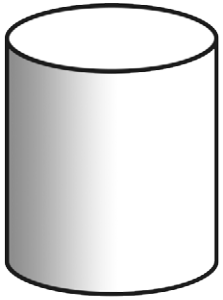

Number of faces _____
Number of vertices _____
Name _____

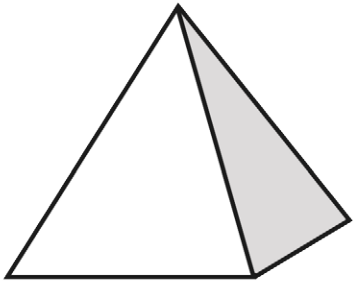

Number of faces _____
Number of vertices _____
Name _____

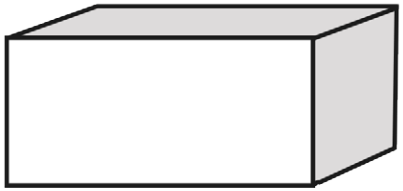

Number of faces _____
Number of vertices _____
Name _____

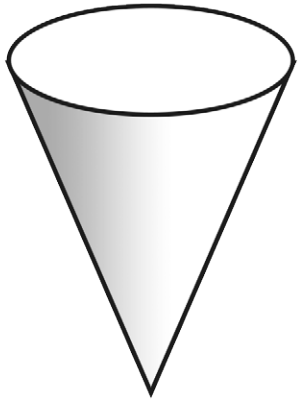

Number of faces _____
Number of vertices _____
Name _____

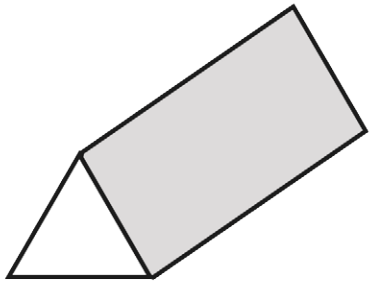

Number of faces _____
Number of vertices _____
Name _____

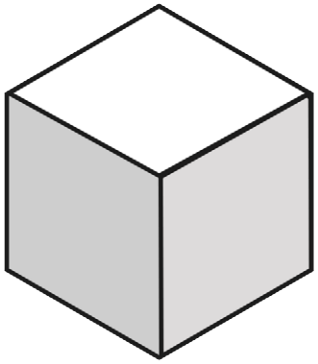

Number of faces _____
Number of vertices _____
Name _____

twinkl

visit twinkl.com

twinkl Quality Standard Approved