Stage 2 Maths: Joining Sets to 20

I am learning to: Add by joining sets to 20.

Write the missing numbers under the pictures.

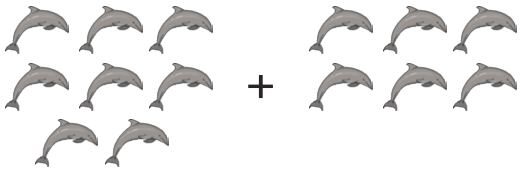

____ + ____ = ____

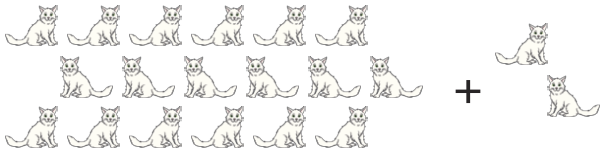

____ + ____ = ____

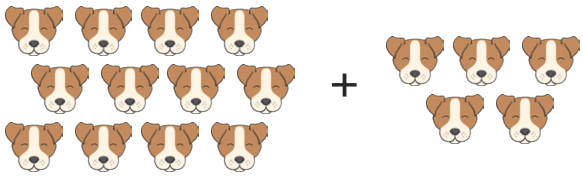

____ + ____ = ____

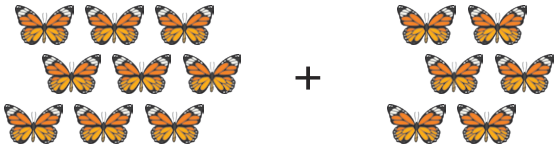

____ + ____ = ____

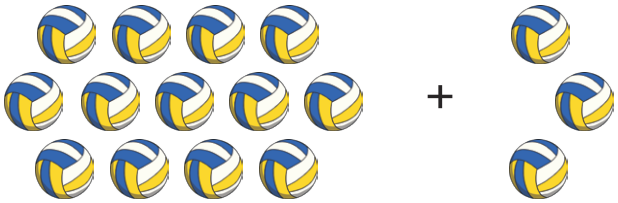

____ + ____ = ____

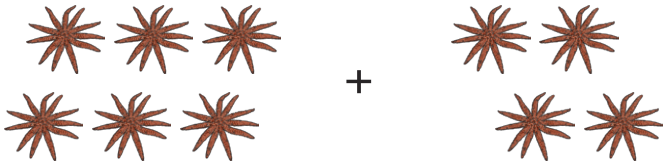

____ + ____ = ____

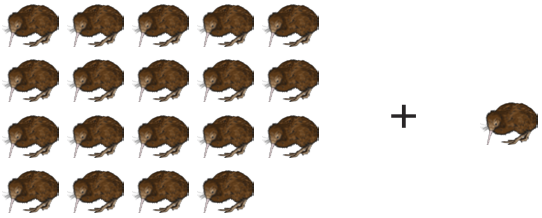

____ + ____ = ____

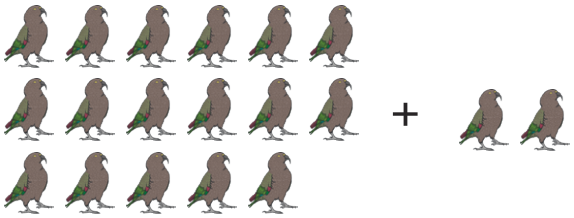

____ + ____ = ____

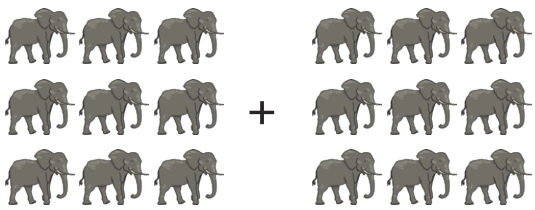

____ + ____ = ____

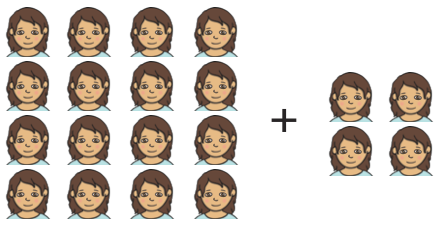

____ + ____ = ____

Stage 2 Maths: Joining Sets to 20 **Answers**

I am learning to: Add by joining sets to 20.

Write the missing numbers under the pictures.

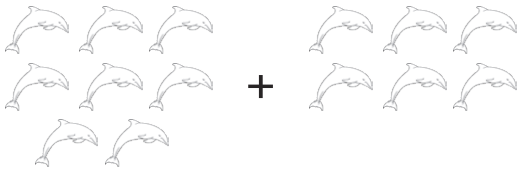

8 + 6 = 14

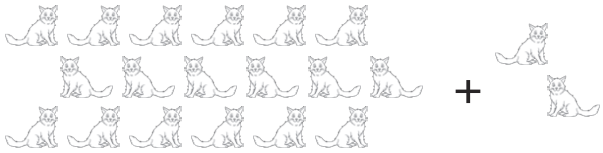

18 + 2 = 20

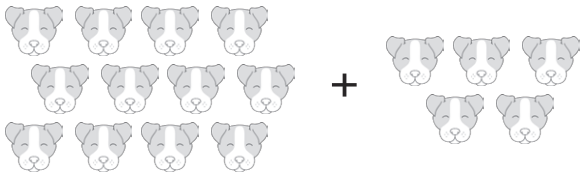

12 + 5 = 17

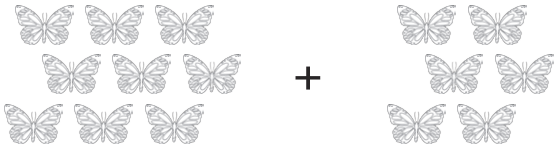

9 + 6 = 15

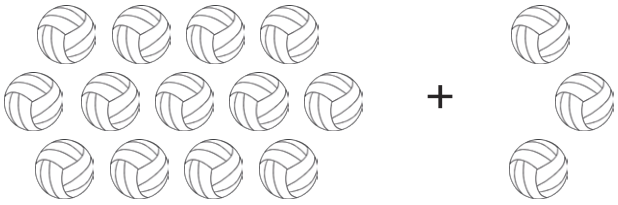

13 + 3 = 16

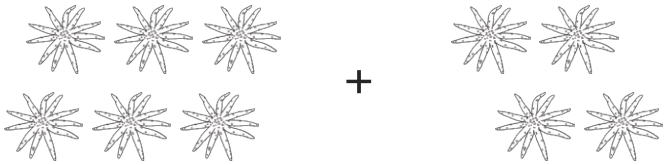

6 + 4 = 10

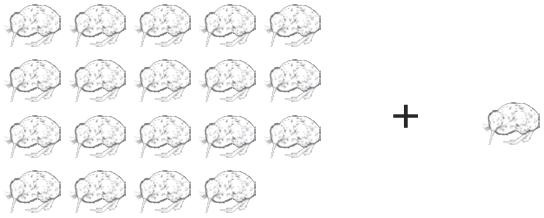

19 + 1 = 20

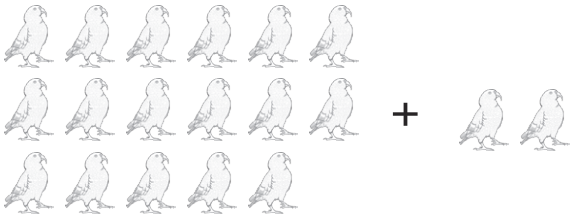

17 + 2 = 19

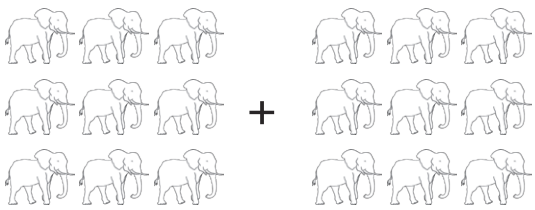

9 + 9 = 18

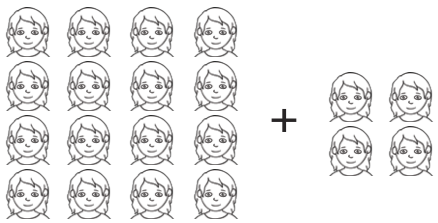

16 + 4 = 20